Cucumber Counting!

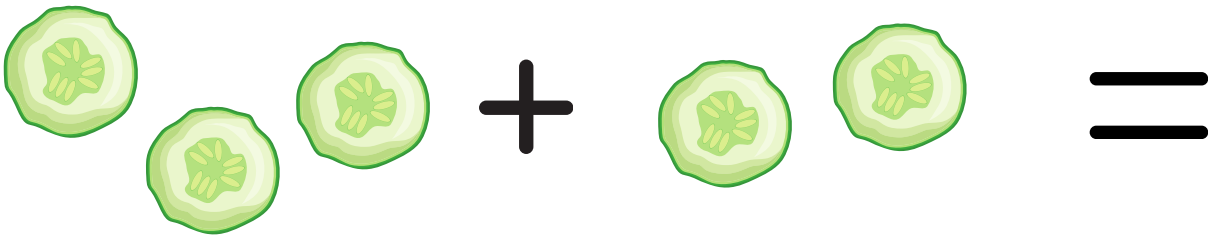

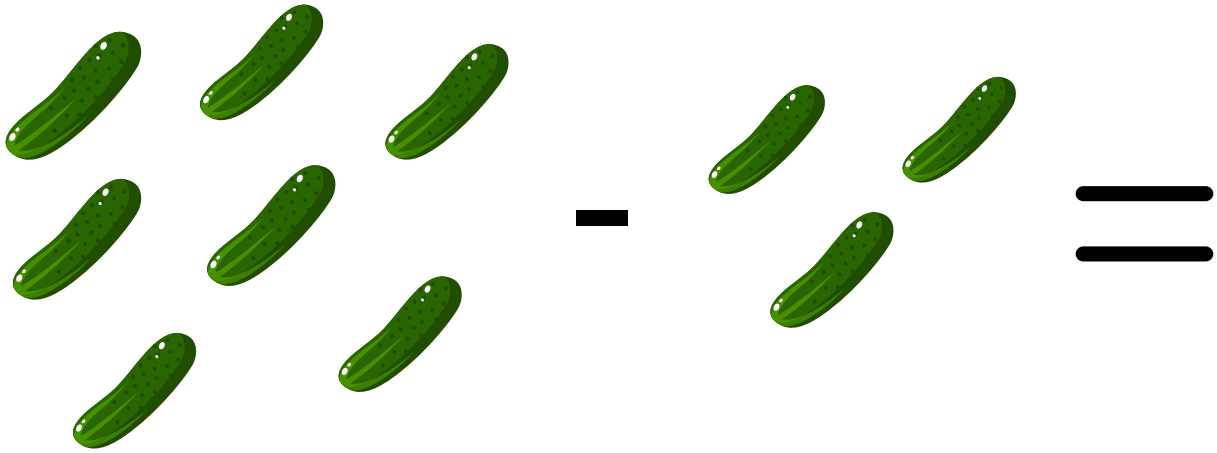

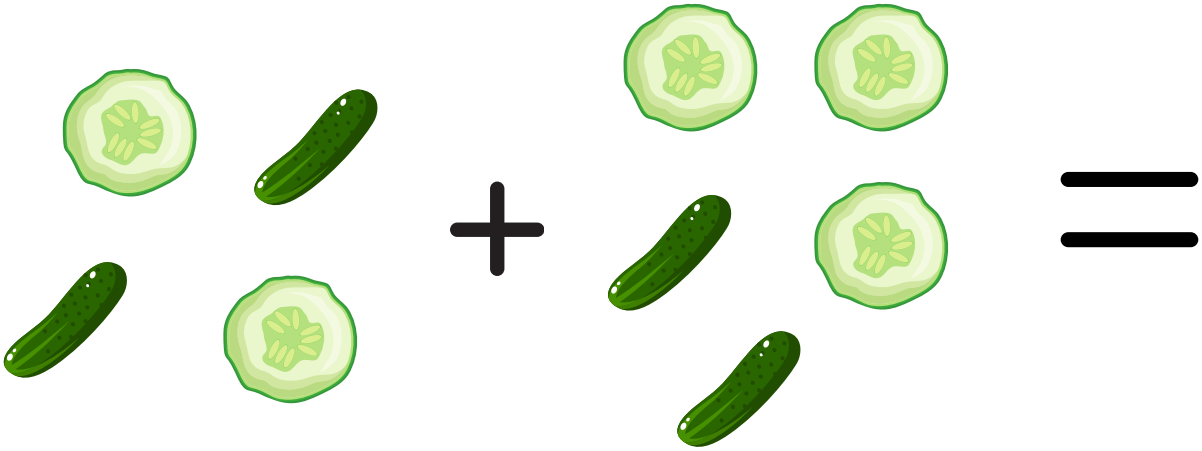

Add or subtract the cucumbers in all 3 problems and answer the questions at the bottom!

How many 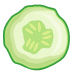 cucumbers are on this page? _____

How many 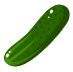 cucumbers are on this page? _____